1.

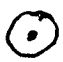

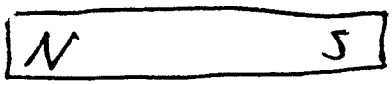

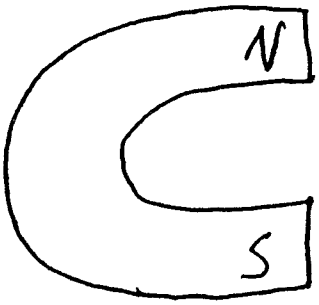

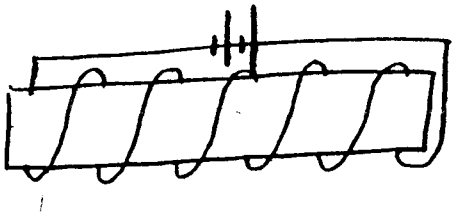

Draw the resulting magnetic fields

2.

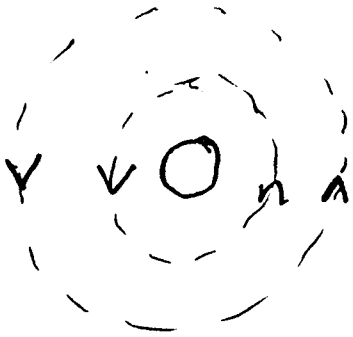

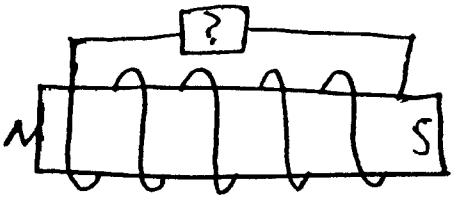

Draw the direction of the current.

3.

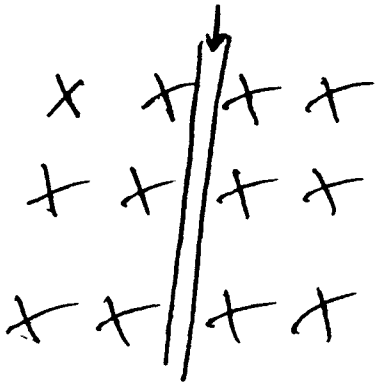

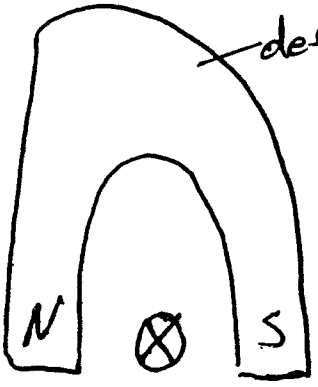

Draw the direction of the force on the wire